Prénom .....

Date .....

Le jeu du recto-verso – Table du 2

2 + 0	2
2 + 1	3
2 + 2	4
2 + 3	5
2 + 4	6
2 + 5	7
2 + 6	8
2 + 7	9
2 + 8	10
2 + 9	11
2 + 10	12

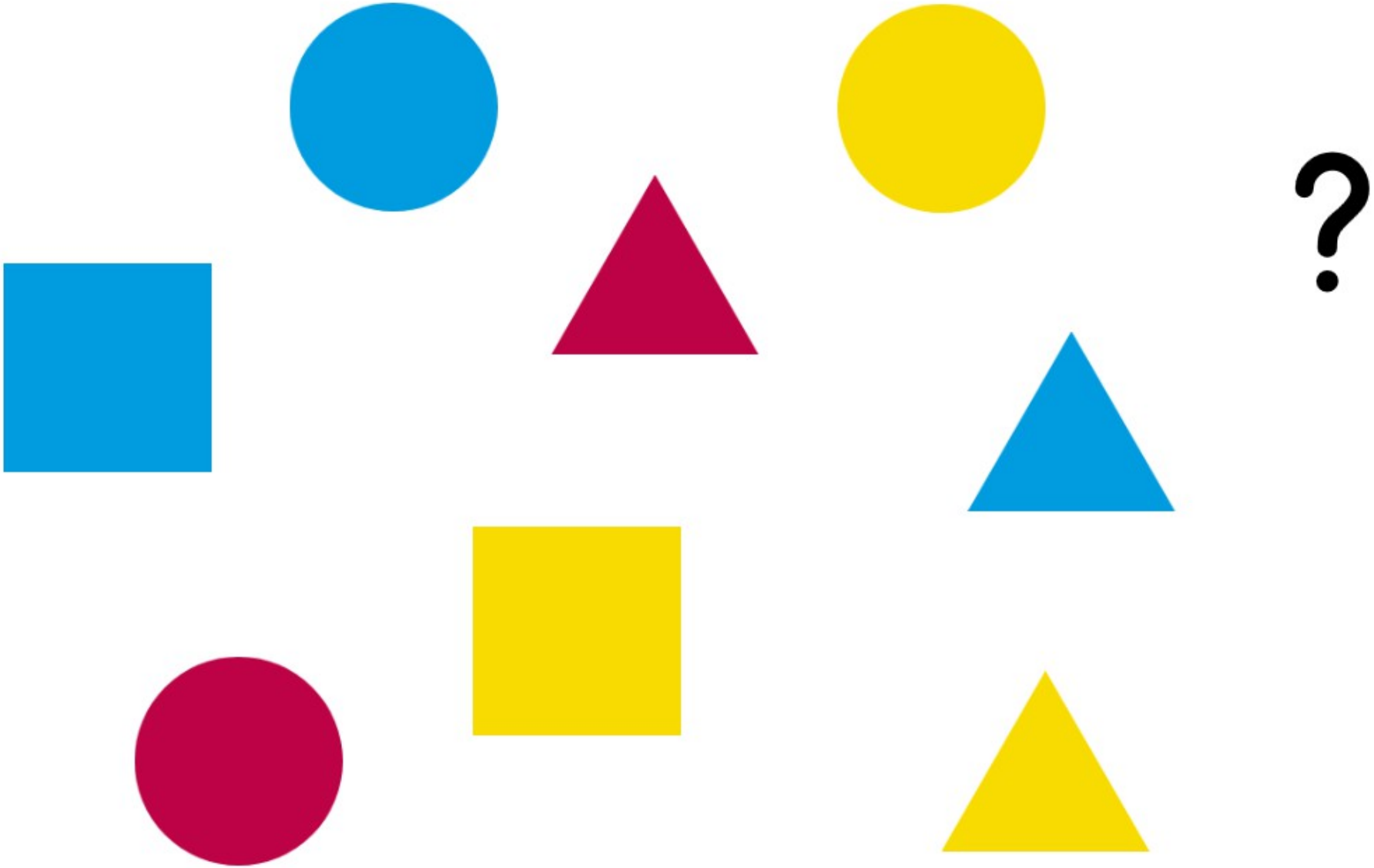

Dessine la figure qui manque.

Je classe les figures pour vérifier.

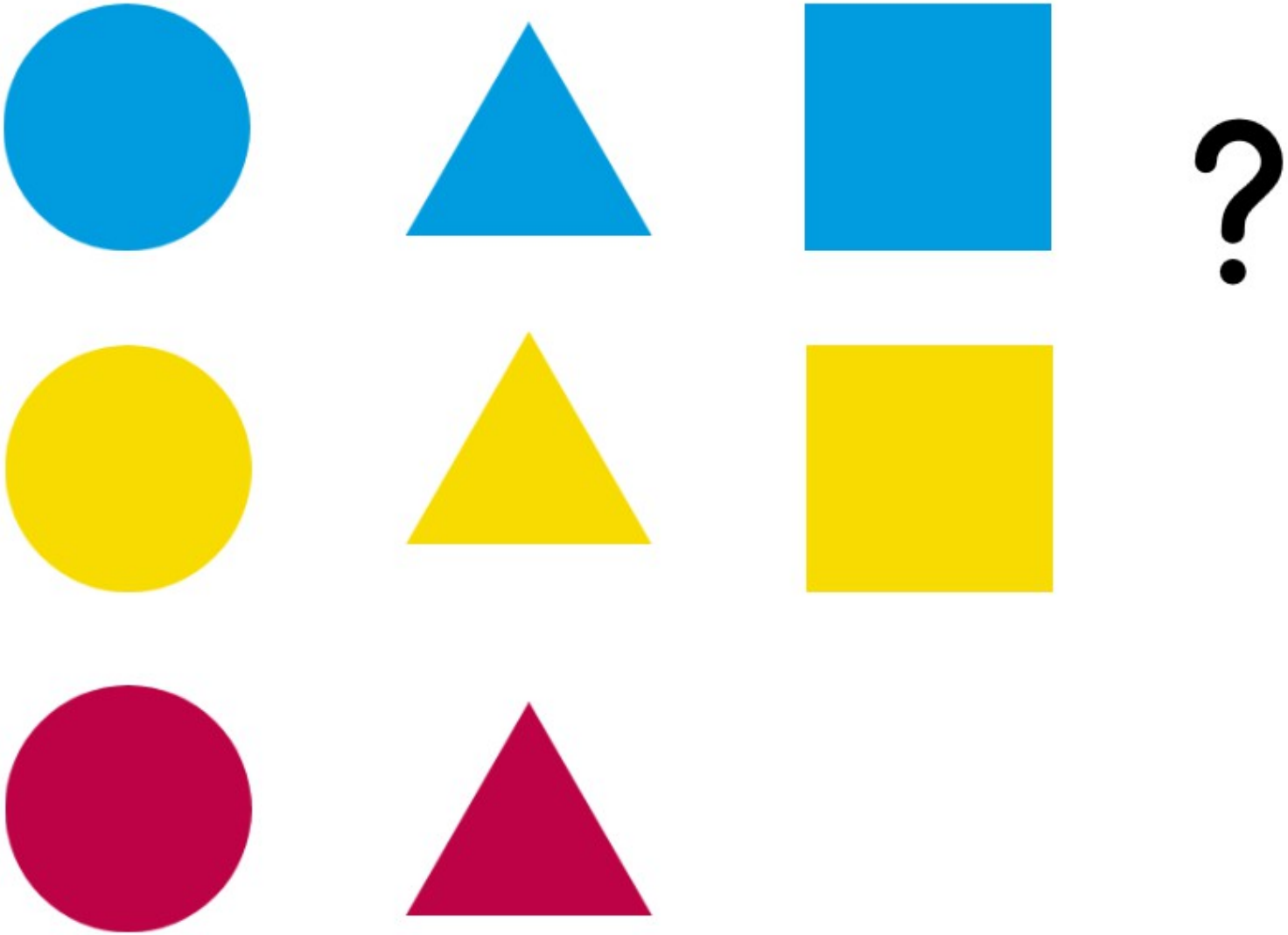

Dessine la figure qui manque.

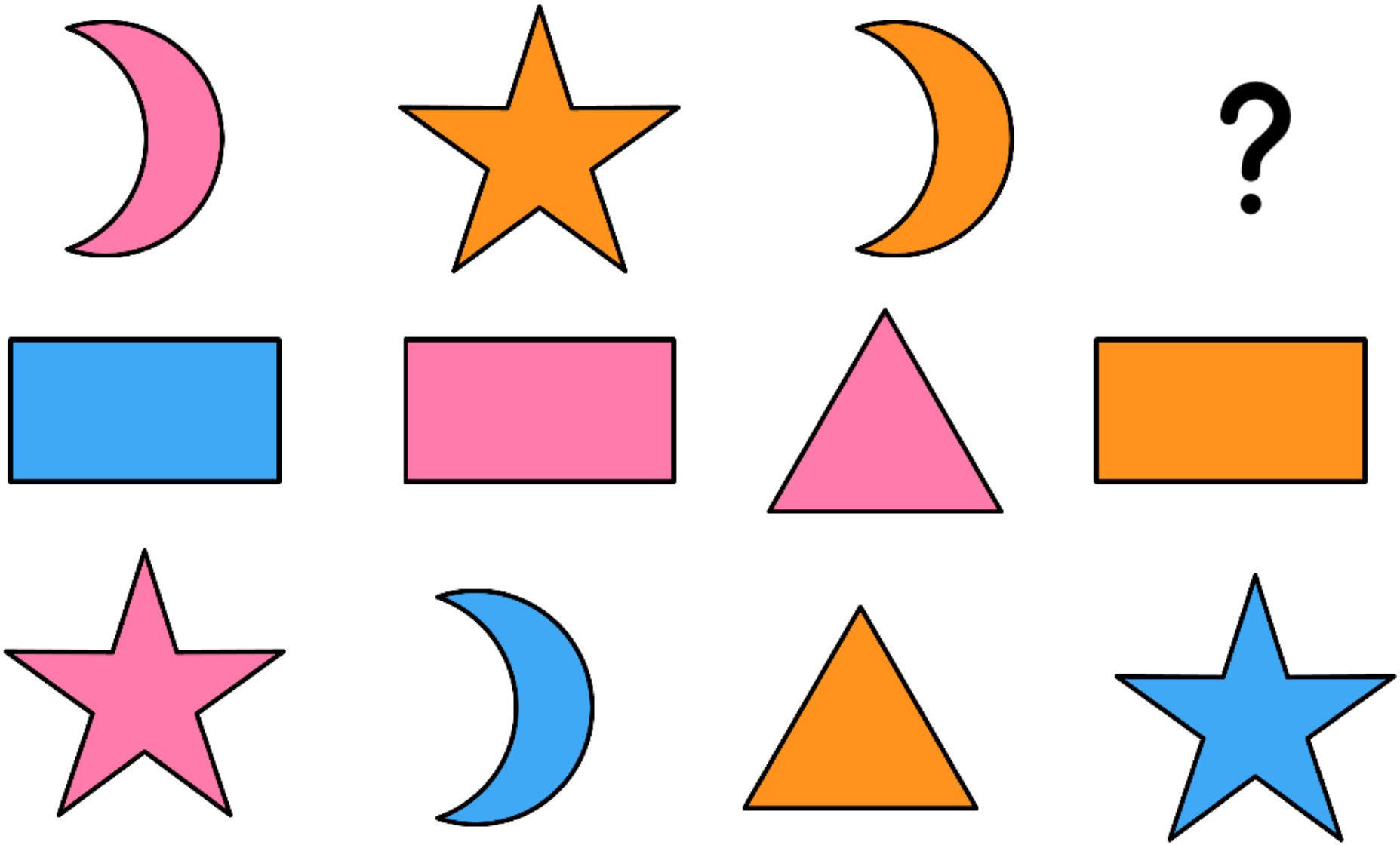

Je classe les figures pour vérifier.

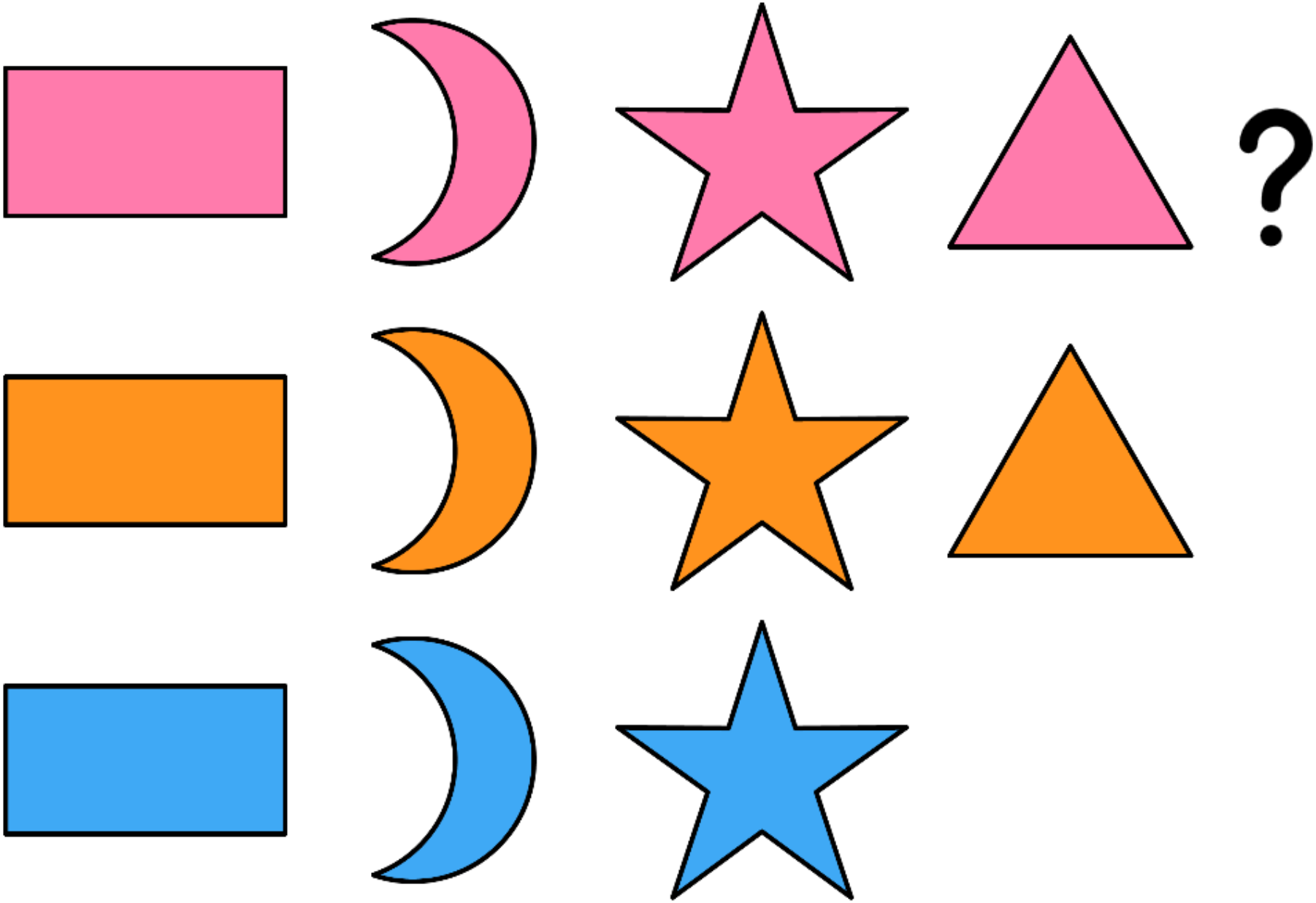

Dessine la figure qui manque.

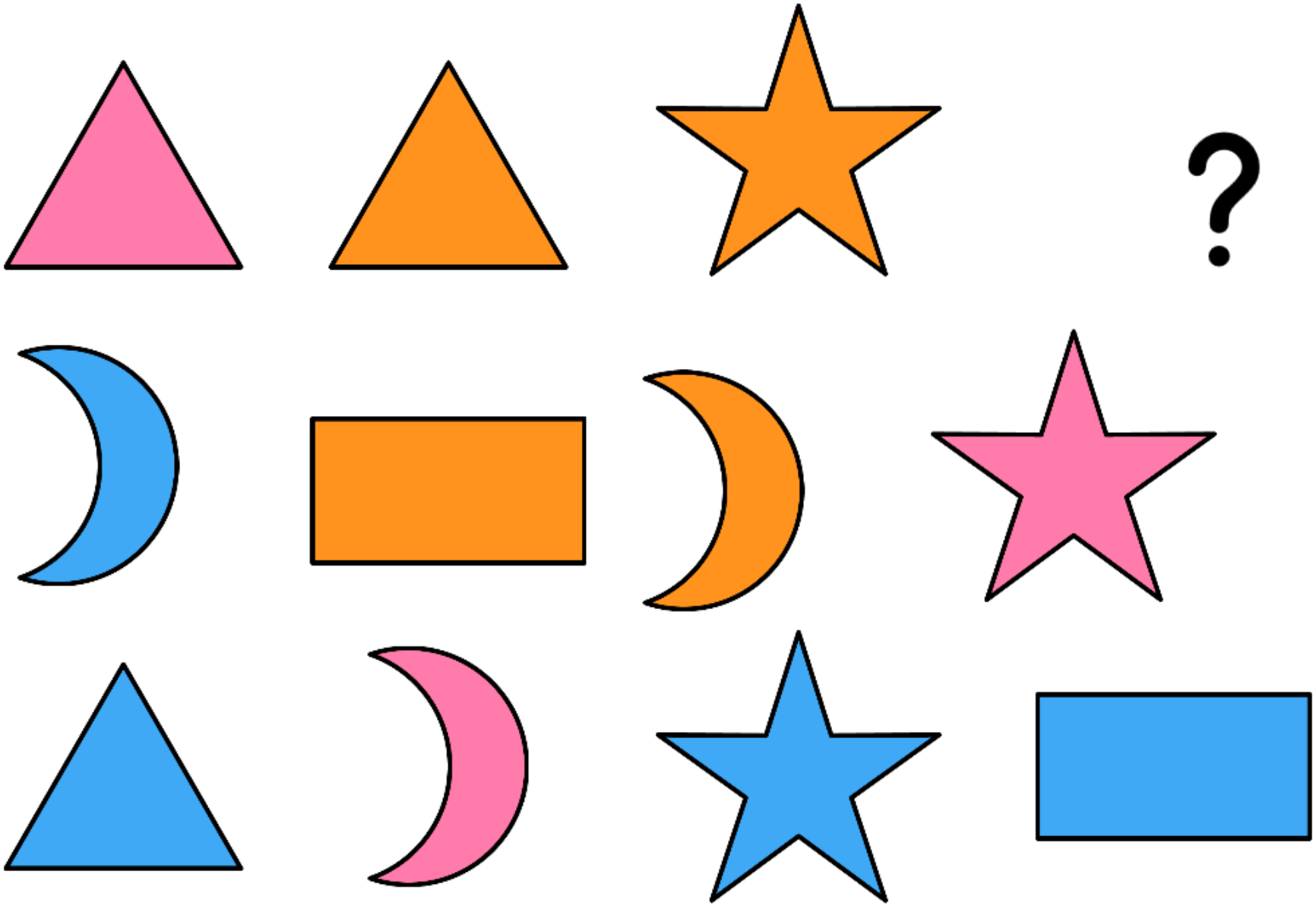

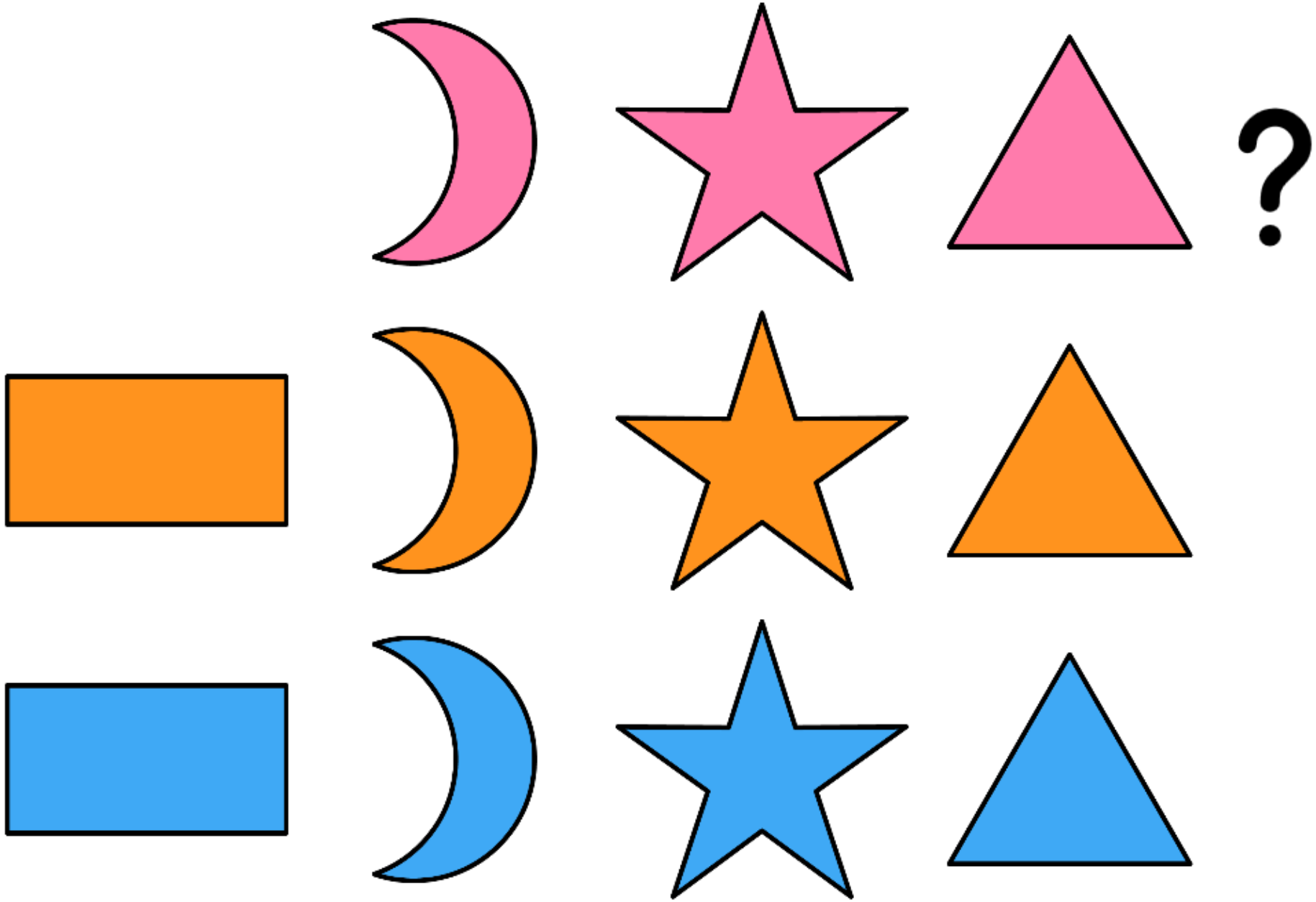